SURFIN' *through* SUMMER

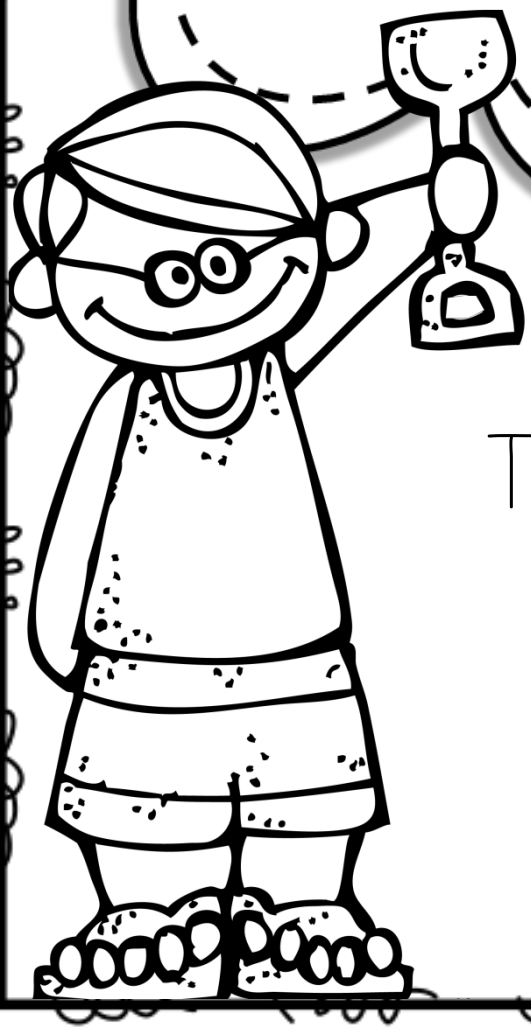

This book belongs to:

PLANE Shapes

plane shapes

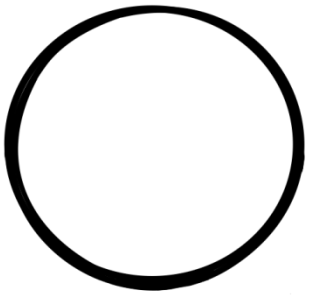

Identify the shapes below. Write the name of the shape. Write the number of sides and corners that each shape has.

Shape: _____

Number of sides: _____

Number of corners: _____

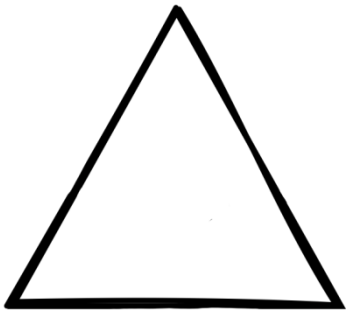

Shape: _____

Number of sides: _____

Number of corners: _____

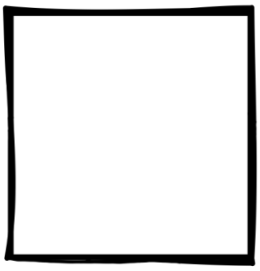

Shape: _____

Number of sides: _____

Number of corners: _____

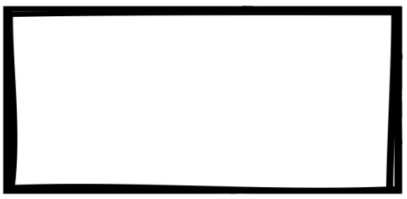

Shape: _____

Number of sides: _____

Number of corners: _____

Jessica Travis

PLANE Shapes

plane shapes

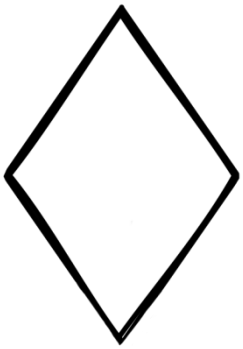

Identify the shapes below. Write the name of the shape. Write the number of sides and corners that each shape has.

Shape: _____

Number of sides: _____

Number of corners: _____

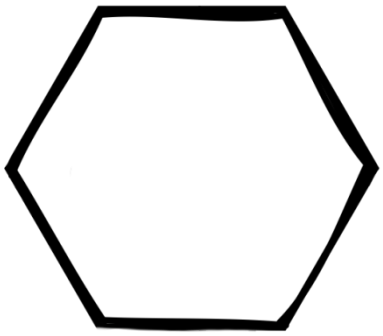

Shape: _____

Number of sides: _____

Number of corners: _____

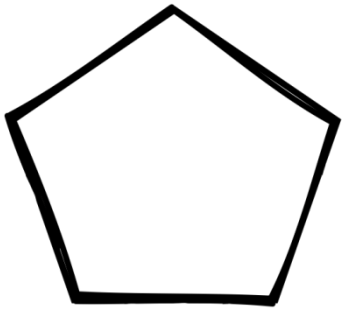

Shape: _____

Number of sides: _____

Number of corners: _____

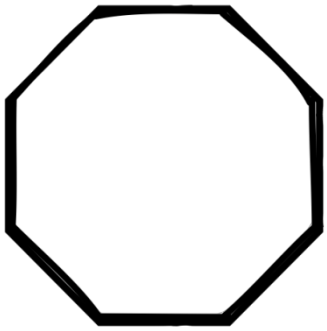

Shape: _____

Number of sides: _____

Number of corners: _____

Jessica Travis

LONG Vowels (silent e)

long vowels

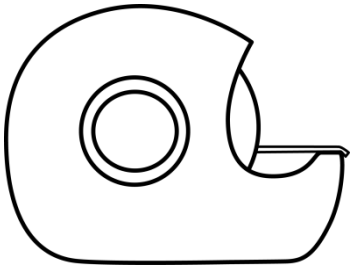

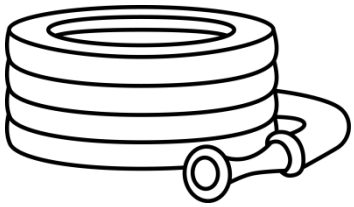

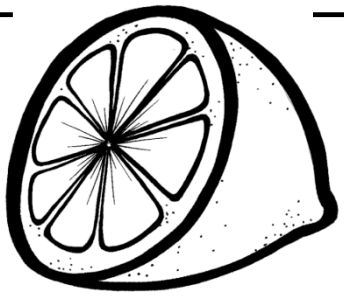

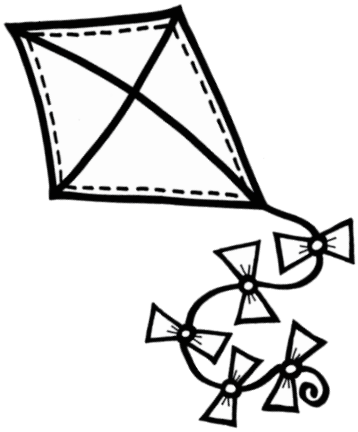

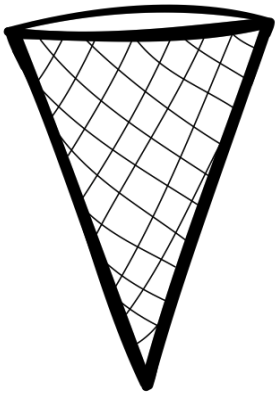

Look at the pictures below. Spell and write the word under each picture. Remember your silent e rule!

Jessica Travis

ALL ABOUT Patterns

patterns

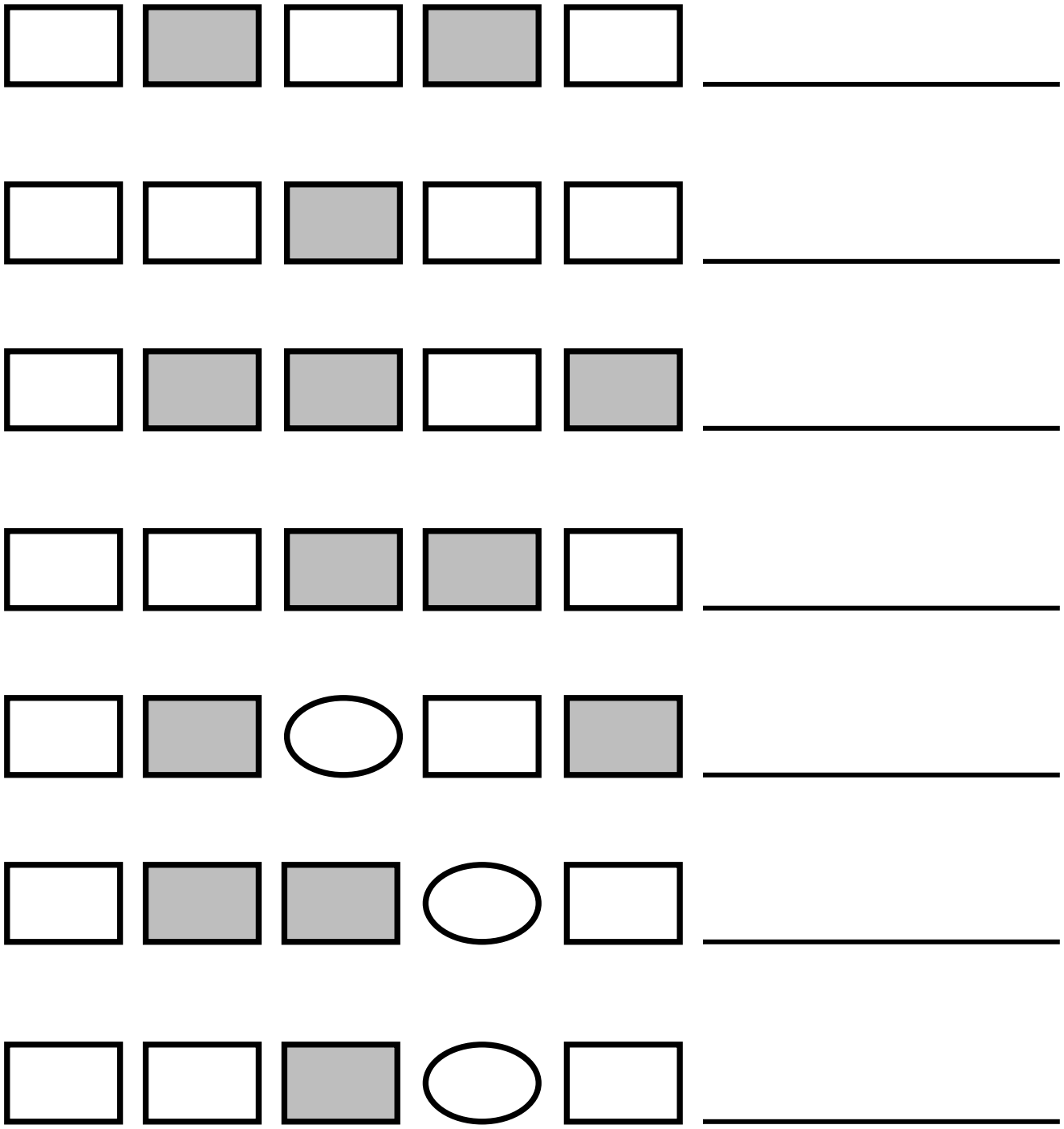

Look at each pattern below.
Extend each pattern below.
Label each pattern by writing the letters in the boxes.

Jessica Travis

SOLID Shapes

solid shapes

Identify the shapes below. Write the name of the shape.
Write the number of faces that each shape has

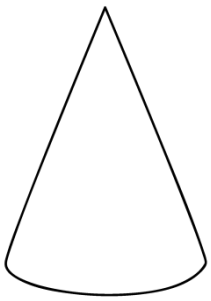

Shape: _____

Number of faces _____

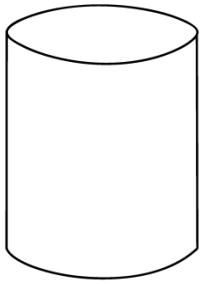

Shape: _____

Number of faces _____

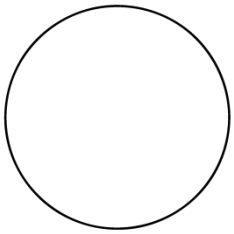

Shape: _____

Number of faces _____

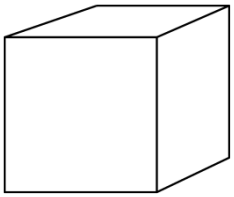

Shape: _____

Number of faces _____

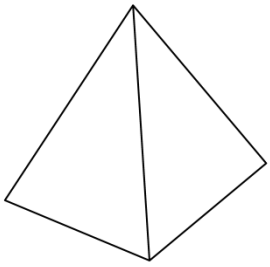

Shape: _____

Number of faces _____

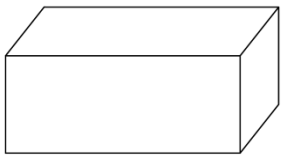

Shape: _____

Number of faces _____

Jessica Travis

ALL ABOUT *Nouns*

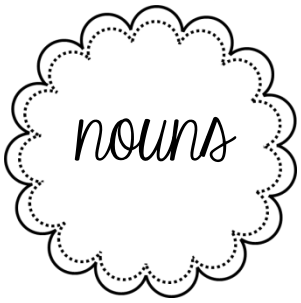

Read the words in the boxes below. Follow the code:
Person – red Place – blue Thing – green

mom	school	book
toy	nurse	zoo
store	car	baby
sister	pencil	fair
shoes	office	girl

Record your information:
How many did you find of each:

_____ people _____ places _____ things

Jessica Travis

ADDITION to ten

add to 10

Read the addition number problems below.
Write the sum to complete the number sentence.

5 + 3 =	6 + 1 =	4 + 4 =
8 + 2 =	7 + 0 =	9 + 1 =
3 + 3 =	6 + 4 =	5 + 0 =

6 +3 _____	4 +2 _____	8 +1 _____
5 +5 _____	7 +1 _____	10 +0 _____

Jessica Travis

ALL ABOUT Digraphs

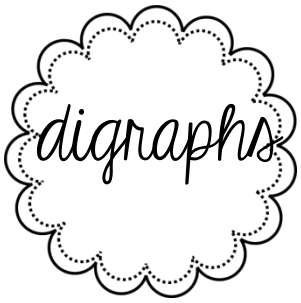

Look at the pictures below. Write in the digraph that is included in the word below.

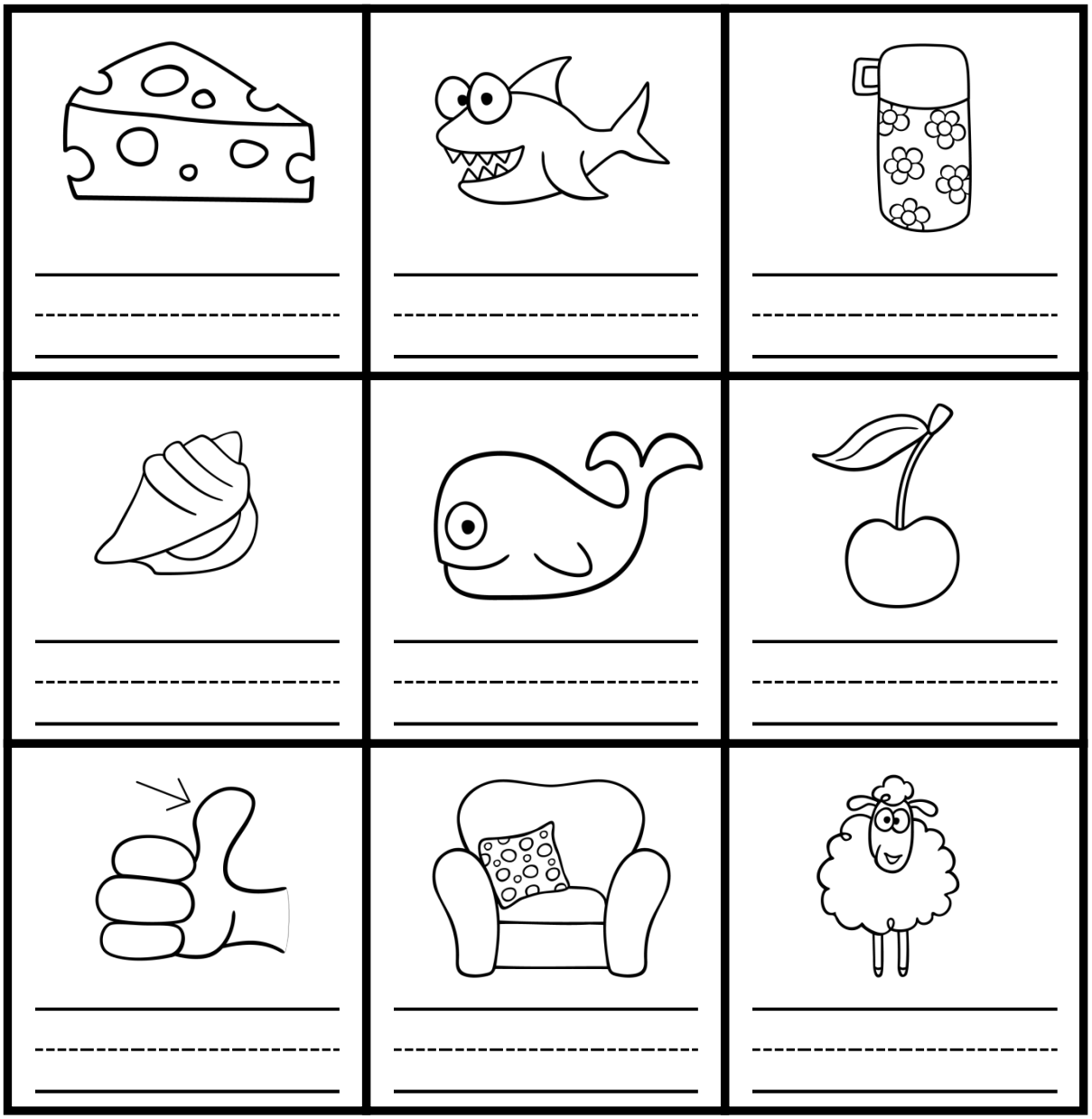

Challenge: Write the entire word under each picture.

Jessica Travis

SUBTRACTION to ten

subtract to 10

Read the subtraction number problems below.
Write the difference to complete the number sentence.

9 - 2 =	7 - 3 =	6 - 1 =
8 - 4 =	5 - 5 =	4 - 2 =
10 - 3 =	7 - 6 =	8 - 7 =

9 - 5 _____	10 - 5 _____	6 - 0 _____
8 - 2 _____	7 - 4 _____	8 -1 _____

Jessica Travis

FACT & Fantasy

Read the descriptions below. Write FACT or FANTASY under each description.

fact & fantasy

The dog eats a bone.	The bird is flying.	A frog can draw a picture.
My mom is baking cookies.	An elephant is ice skating.	The cat goes shopping.
The mouse eats the cheese.	A fish can play the piano.	My sister plays soccer.

Fact is: _____

Fantasy is: _____

Jessica Travis

FACT *families*

Read the three numbers below. Complete the fact families for each of the sets below..

fact families

6	8	14
___ +	___ =	___
___ +	___ =	___
___ -	___ =	___
___ -	___ =	___

7	9	16
___ +	___ =	___
___ +	___ =	___
___ -	___ =	___
___ -	___ =	___

5	7	12
___ +	___ =	___
___ +	___ =	___
___ -	___ =	___
___ -	___ =	___

9	10	19
___ +	___ =	___
___ +	___ =	___
___ -	___ =	___
___ -	___ =	___

Jessica Travis

ALL ABOUT Blends

blends

Look at the pictures below. Write in the blend that is included in the word below.

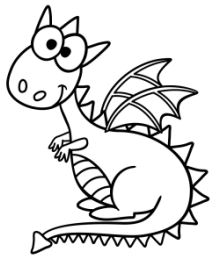	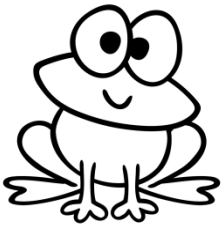	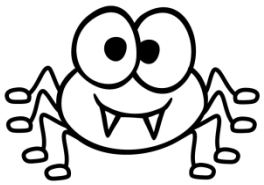
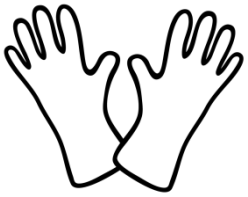	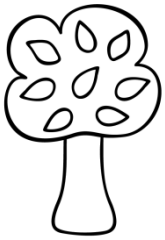	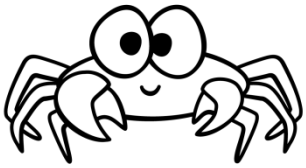
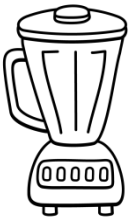	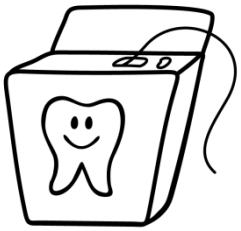	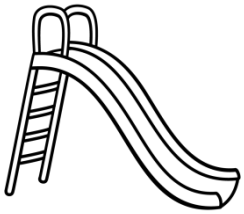

Challenge: Write the entire word under each picture.

Jessica Travis

COMPARING Numbers

compare

> = <

Write the correct symbol below to compare the two numbers. Use; <, >, or =.

43 86	55 39	17 17
10 62	58 72	13 5
83 83	37 26	21 44

Circle the numbers that are greater than 50.

21 57	83 19	63 89

Circle the numbers that are less than 50.

35 28	59 48	17 66

Jessica Travis

ALL ABOUT *Verbs*

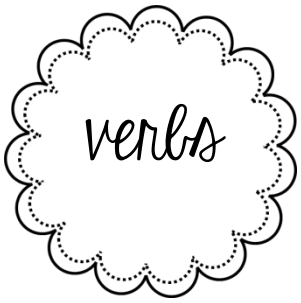

Read the words below.
If the word is a VERB, color the box YELLOW
All other words: color blue.

run	hop	cat
toy	swim	jump
eat	sing	dance
read	kid	fox
walk	zebra	skip

Record your information:
How many did you find of each:

_____ verbs _____ other words

Jessica Travis

ORDERING Numbers

order numbers

Identify the numbers in each box. Follow the directions above each set of boxes...

Write the numbers from greatest to least:

14, 28, 7, 18	9, 25, 11, 23
____	____
____	____
____	____
____	____

Write the numbers from least to greatest.

20, 13, 5, 21	2, 15, 6, 13
____	____
____	____
____	____
____	____

Jessica Travis

CHARACTER Emotions

emotions

Read the short descriptions below.
Write the emotion the character is feeling.

The boy falls down and scrapes his Knee. He begins to cry.

How does the boy feel?

_____

_____

_____

A girl sees a spider and she screams.

How does the girl feel?

_____

_____

_____

My brother got a new puppy. He was smiling.

How does my brother feel?

_____

_____

_____

I walked into the room. Everyone shouted "Happy Birthday" I didn't Know they were there.

How do I feel?

_____

_____

_____

Jessica Travis

PLACE *Value*

place value

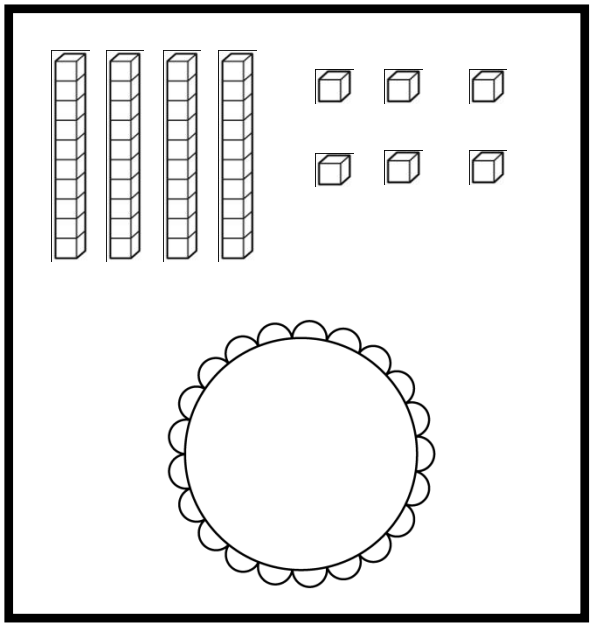

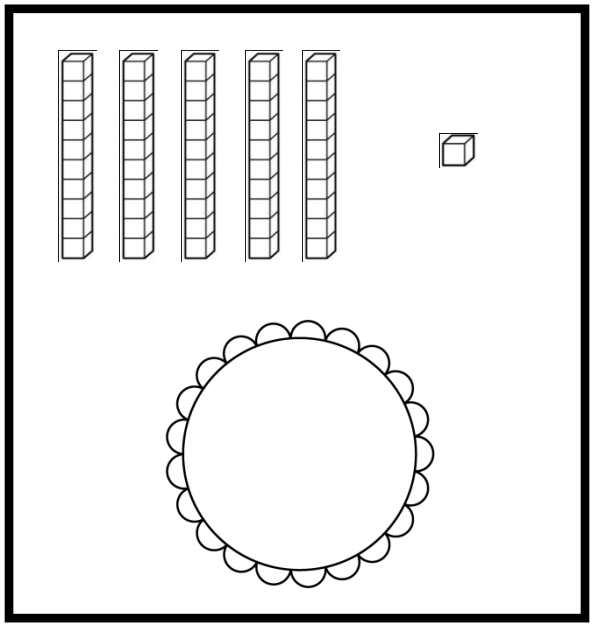

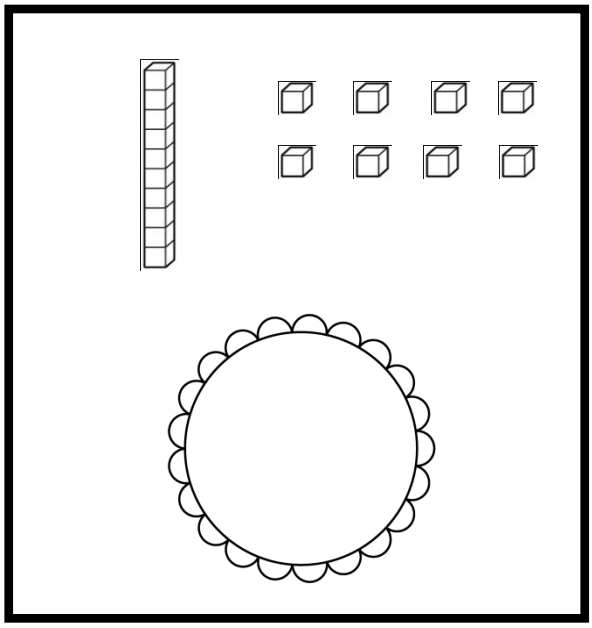

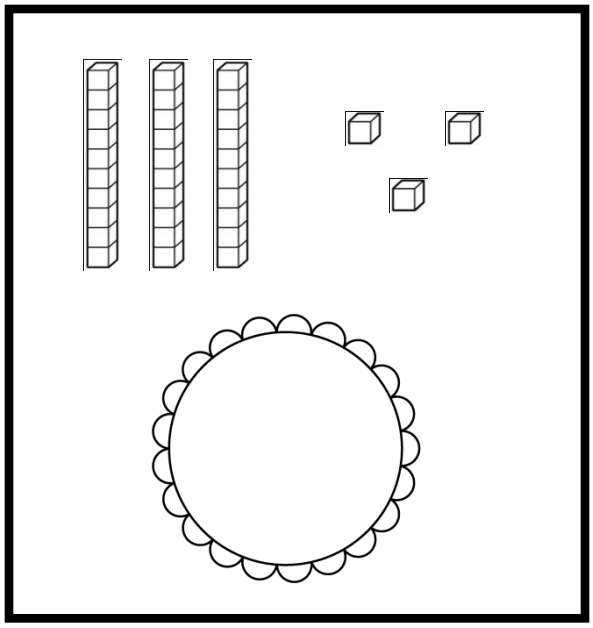

Count the place value blocks in the boxes below.
Write the number in the circle
below the place value blocks.

Jessica Travis

SEQUENCING *Events*

sequence events

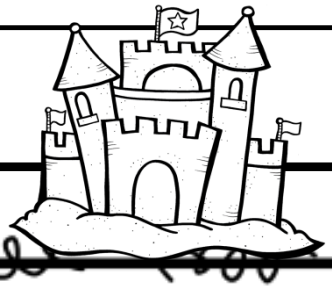

Read the statements below. Re-write the statements in order to sequence the events.

How to Build a Sand Castle

Next, you get sand in the bucket.
First, you get a shovel and a bucket.
Last, you repeat until you have a castle!
Then, you turn the bucket upside down.

How to Build a Sand Castle

Jessica Travis

READING a Graph

reading a graph

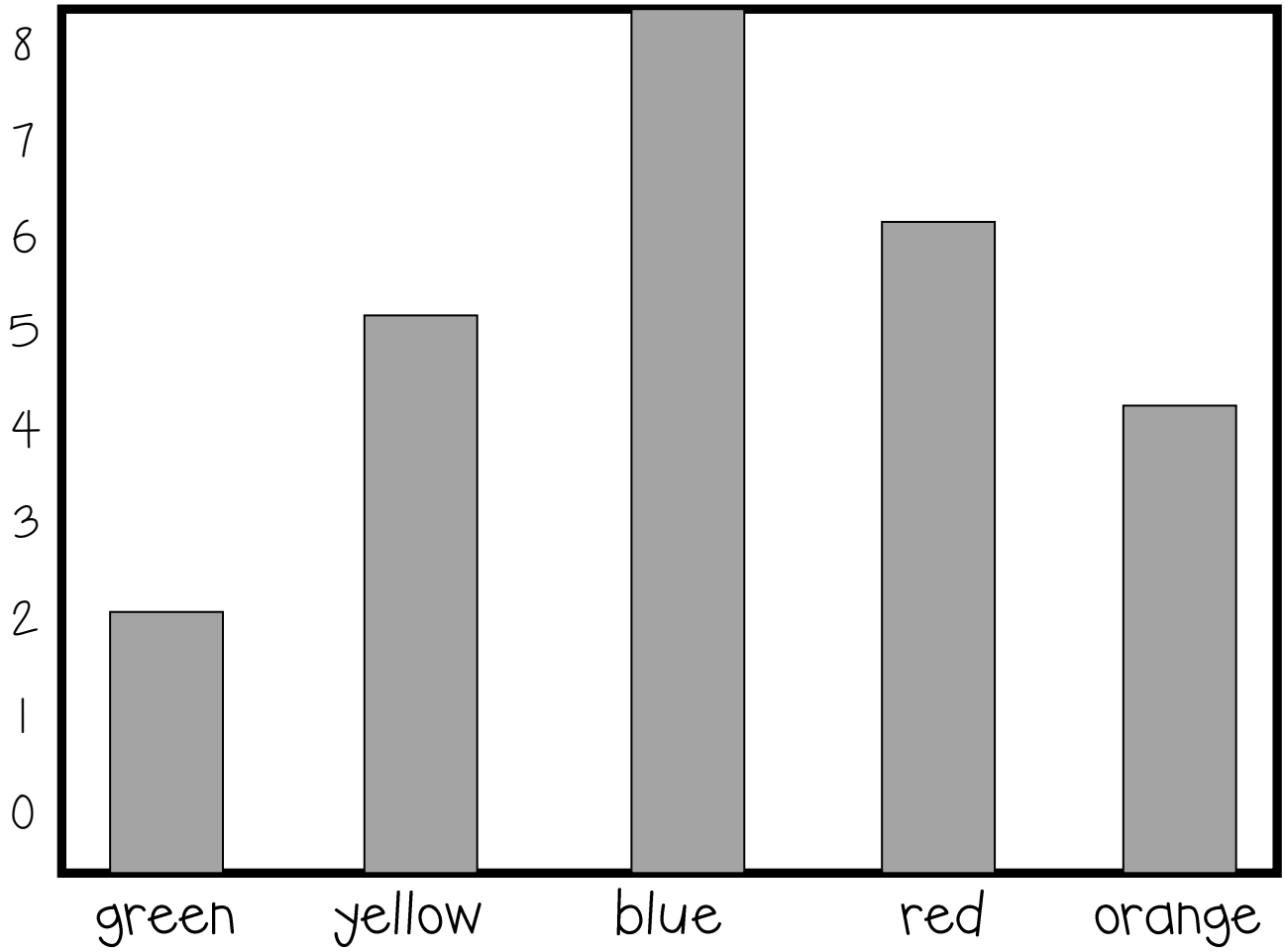

Read the graph below and answer the questions using the graph.

Our Class' Favorite Color

How many students like Yellow? _____

How many students like red AND blue? _____

Which has more? ORANGE GREEN

How many more students like blue than orange? _____

Jessica Travis

ALPHABETICAL Order

abc order

Read the words in each box.
Write the words into alphabetical order.

sand hot beach	
summer ice cream July	
ocean friends sun	

Jessica Travis

SKIP COUNTING by 2

Skip counting

Fill in the number patterns below.
Remember: Skip count by 2's!

2, ____, 6, ____, 10, 12, ____

22, ____, 26, ____, 30, ____

14, ____, ____, 20, 22, ____

____, 8 , ____, 12, 14, ____

24, ____, 28, ____, 32, ____

30, 32, ____, ____, 38, 40,

Jessica Travis

NOUNS & Verbs

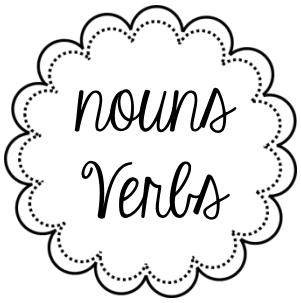

Read the words below.
Color the NOUNS - orange
Color the VERBS - yellow

hop	book	eat
girl	jump	boy
swim	read	frog
tree	dad	throw
pencil	sing	chew

Record your information:
How many did you find of each:

_____ nouns _____ verbs

Jessica Travis

SKIP COUNTING by 5

Skip counting

Fill in the number patterns below.
Remember: Skip count by 5's!

5, ____, 15, ____, 25, 30, ____

25, ____, 35, ____, 45, ____

15, ____, ____, 30, 35, ____

____, 20 , ____, 30, 35, ____

45, ____, 55, ____, 65, ____

35, 40, ____, ____, 55, 60,

Jessica Travis

COMPOUND Words

compound words

Look at the two pictures below. Put the two pictures together. Write the new compound word.

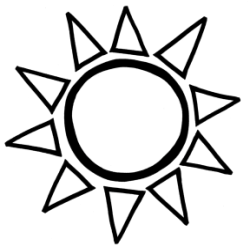
+
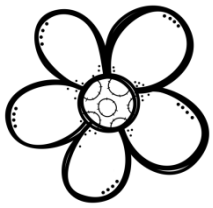

_____

_____

_____

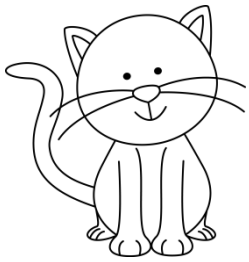
+
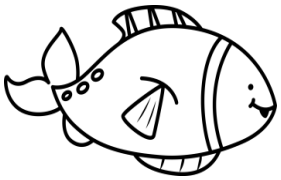

_____

_____

_____

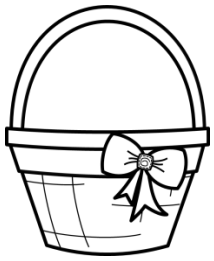
+
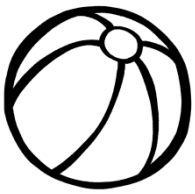

_____

_____

_____

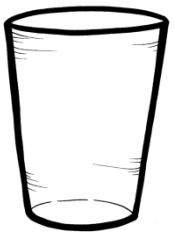
+
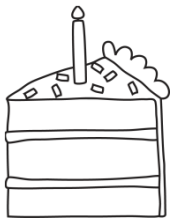

_____

_____

_____

Circle the compound words:

goldfish toothbrush bike starfish

baseball toys airplane lipstick

Jessica Travis

ADDITION to twenty

add to 20

Read the addition number problems below.
Write the sum to complete the number sentence.

12 + 5 =	10 + 4 =	8 + 8 =
7 + 6 =	9 + 6 =	11 + 9 =
8 + 5 =	12 + 7 =	13 + 7 =

16 + 3 _____	12 +2 _____	18 +1 _____
20 +0 _____	13 +5 _____	14 +5 _____

Jessica Travis

CONTRACTIONS

contractions

Read the contractions below. Follow the directions for each section below.

Write the contraction for the two words below:

do + not = _____

is + not = _____

she + is = _____

Circle the words that are contractions below:

didn't

can't

wasn't

put

said

they

I've

she'll

Jessica Travis

SUBTRACTION to twenty

subtract to 20

Read the subtraction number problems below.
Write the difference to complete the number sentence.

13 - 2 =	17 - 5 =	15 - 5 =
12 - 4 =	19 - 6 =	20 - 4 =
14 - 7 =	18 - 3 =	16 - 0 =

18 - 5 _____	20 - 6 _____	16 - 8 _____
17 - 1 _____	12 - 3 _____	19 - 2 _____

Jessica Travis

ALL ABOUT Punctuation

Read the sentences below. Write in the correct punctuation to complete the sentence. (. , ?)

The sun is yellow and hot

Do you know how to surf

Can I build a sand castle with you

I want to go play in the water

The waves are really big

How do you dig for shells

Jessica Travis

ALL ABOUT *Money*

money

Identify the coins in the boxes below.
Write the amount of each coin in the box.

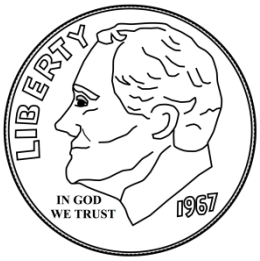

_____¢

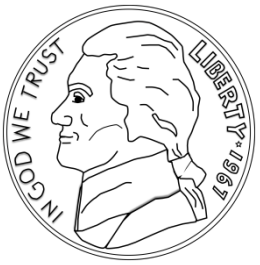

_____¢

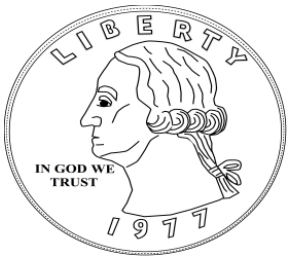

_____¢

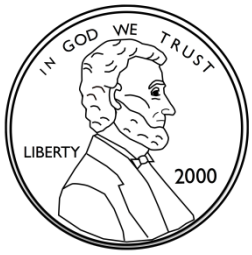

_____¢

If I had ❷ nickels and ❶ penny, how much money do I have?

_____¢

If I had ❸ dimes and ❶ nickel, how much money do I have?

_____¢

Jessica Travis

ALL ABOUT *Adverbs*

adverbs

Read the sentences below. Circle the adverb in the sentence and write the adverb on the line below.

The boy runs quickly.

How did the boy run?

_____

_____

_____

The dog barks loudly.

How did the dog bark?

_____

_____

_____

The girl talks softly.

How did the girl talk?

_____

_____

_____

A bird flies backwards.

How did the bird fly?

_____

_____

_____

Jessica Travis

TELLING *Time*

telling time

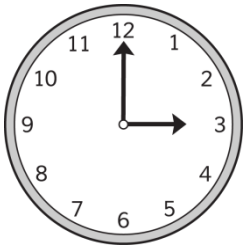

Look at the clocks below.
Circle HOUR or HALF HOUR
Write the digital time below the clock.

hour

half hour

_____:_____

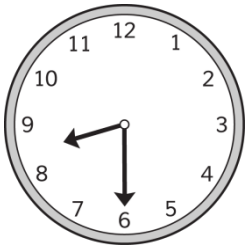

hour

half hour

_____:_____

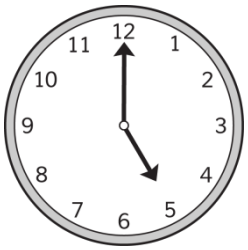

hour

half hour

_____:_____

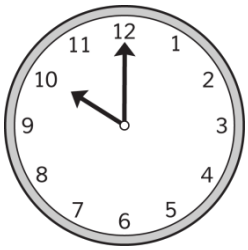

hour

half hour

_____:_____

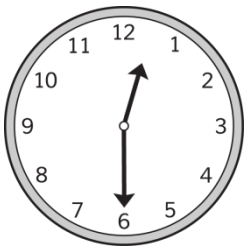

hour

half hour

_____:_____

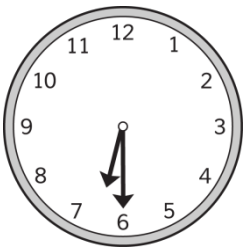

hour

half hour

_____:_____

Jessica Travis

FUN WITH Prepositions

prepo-
sitions

Read the sentences below.
Circle the preposition in each sentence.

The bug is on the log.

A bird is flying over the tree.

The plane is in the clouds.

The fish swims under the water.

My cat runs around the house.

A car drives up the hill.

Jessica Travis

BLENDS & Digraphs

blends & digraphs

Identify the words below.
If the word has a blend - color YELLOW
If the word has a digraph - color RED

three	clock	shell
prize	whale	grapes
thumb	sheet	frog

Write the word under the picture.

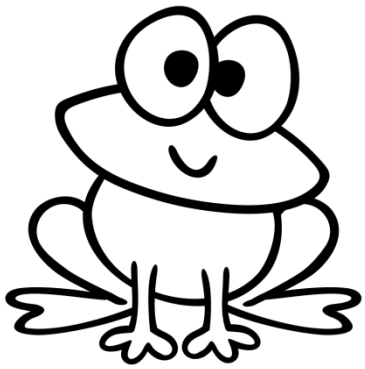	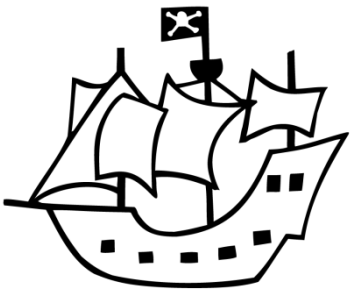	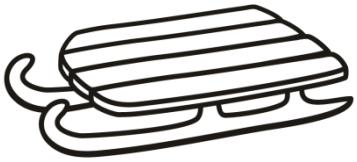

Jessica Travis

MIXED Add & Subtract

add & subtract

Read the addition and subtraction number sentences below
Write the answer to complete the problem.

16 - 3 =	11 + 8 =	5 + 9 =
13 + 5 =	17 - 2 =	20 - 1 =
15 - 8 =	12 + 6 =	16 + 0 =

17 - 4 _____	13 + 3 _____	11 - 5 _____
12 + 8 _____	19 - 6 _____	14 + 4 _____

Jessica Travis

LONG & SHORT Vowels

long & short vowels

Read the words below.
If the word is a short vowel - color GREEN
If the word is a long vowel - color BLUE

cake	pig	bone
tube	bike	dog
sun	rake	bed

Write the word under the picture.

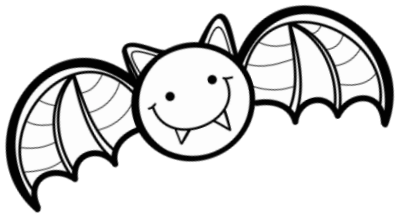	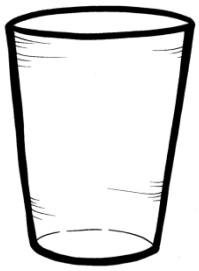	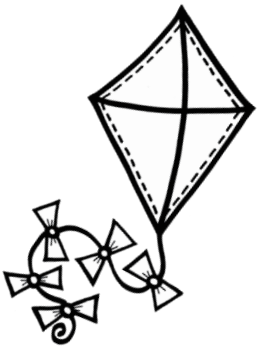

Jessica Travis

SIGHT WORDS Primer

sight words

.Find the list of sight words in the puzzle below.
Circle the word and mark the word off of your list.

u	m	e	b	l	a	c	k	g
n	w	h	y	d	m	o	e	o
d	h	j	n	k	w	m	v	o
e	o	j	e	i	d	e	k	d
r	w	a	w	m	c	n	i	t
p	d	e	b	h	a	v	e	x
w	m	y	n	r	s	a	w	v
f	o	r	b	a	o	v	z	t
r	j	f	m	y	w	d	n	h
e	a	t	w	h	i	t	e	e
e	u	g	a	k	t	e	h	r
s	o	o	n	s	h	y	n	e
w	j	r	t	l	a	i	y	p

good soon under there want

black come for white saw

with who have new eat

Jessica Travis

DOUBLES Facts

doubles facts

Read and solve the doubles facts below!

4 + 4 =	10 + 10 =	1 + 1 =
8 + 8 =	6 + 6 =	9 + 9 =
2 + 2 =	5 + 5 =	3 + 3 =

9 +9 _____	4 +4 _____	5 +5 _____
8 +8 _____	6 +6 _____	10 +10 _____

Jessica Travis

MAKING Inferences

inference

Read the statements below.
Make an inference and write on the lines below..

The sky is dark and I hear thunder.

I get my jacket, gloves, and scarf.

I hear waves and feel sand on my feet.

Lights are on the tree and gifts are under the tree.

Jessica Travis

SKIP COUNTING by 10

Skip counting

Fill in the number patterns below.
Remember: Skip count by 10's!

10, ____, 30, ____, 50, ____

20, ____, 40, ____, 60, ____

40, ____, ____, 70, 80, ____

____, 60 , ____, 80, 90, ____

30, ____, 50, ____, 70, ____

50, 60, ____, ____, 90, 100

Jessica Travis

VOWEL Digraphs

vowel digraphs

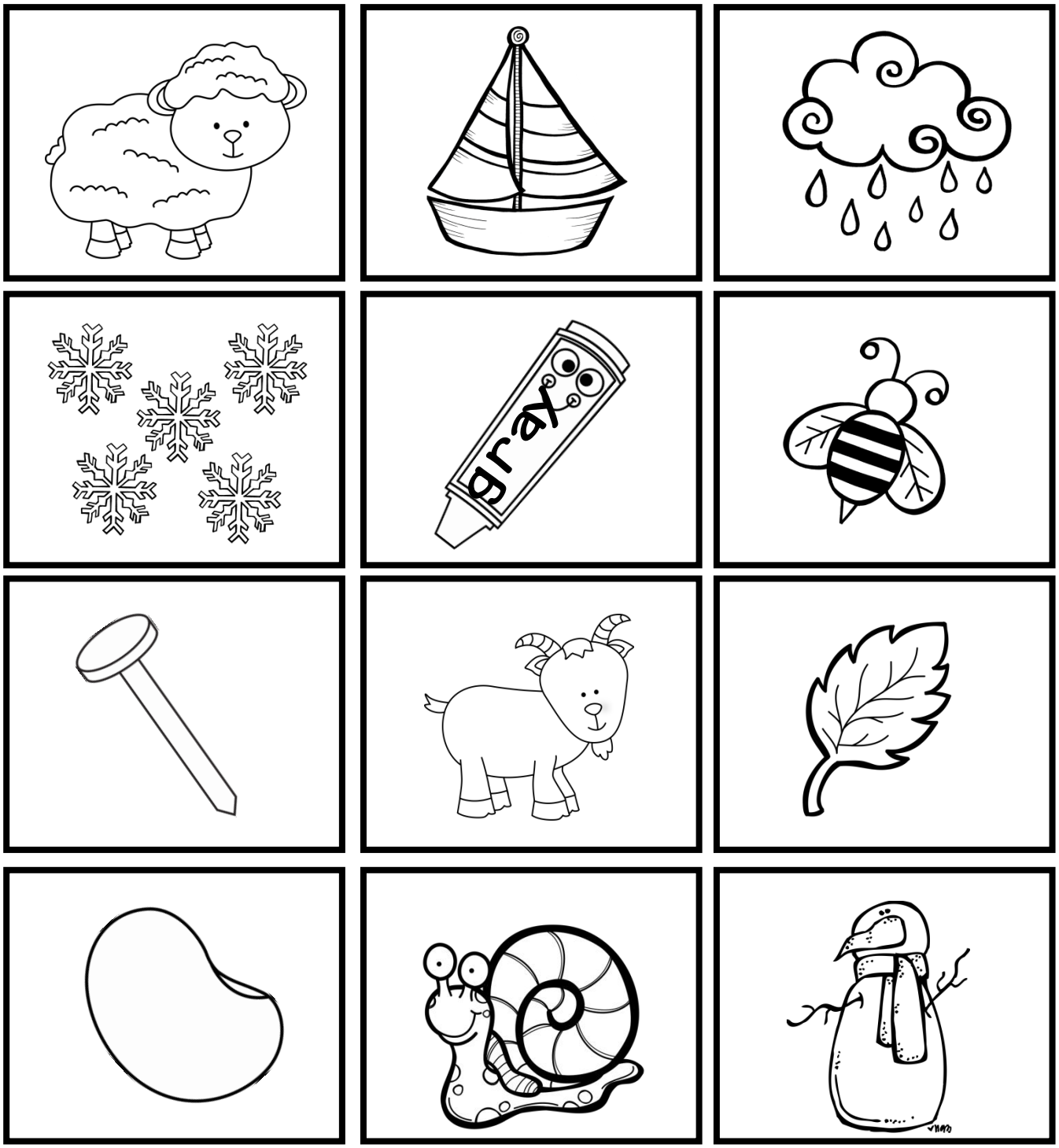

Look at the pictures below. Follow the code:

ai/ay – yellow ee/ea – green oa/ow – blue

Jessica Travis

SKIP COUNTING 2, 5, 10

Skip counting

Fill in the number patterns below.

8, _____, 12, _____, 16, _____

15, _____, 25, _____, 35, _____

50, _____, _____, 80, 90, _____

_____, 4, _____, 8, 10, _____

25, _____, 35, _____, 45, _____

14, 16, _____, _____, 22, 24

Jessica Travis

ALL ABOUT Diphthongs

oi & oy
ou & ow

Look at the pictures below..
Fill in the letters to complete the word.

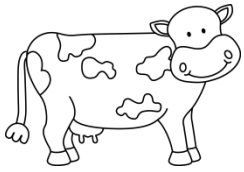	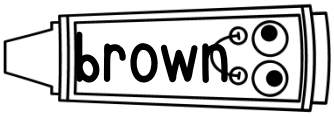	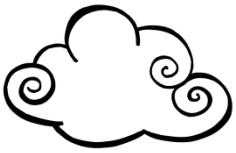
ow	ow	ou
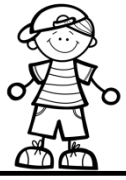	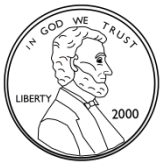	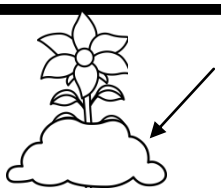
oy	oi	oi

Write a sentence using a word from above:

_____

_____

_____

_____

_____

_____

Jessica Travis

R-CONTROLLED Vowels

r vowels

Identify the words below.
Follow the color code:

ar = yellow or = green ir,er,ur = red

shirt	park	horn
barn	hurt	her
purse	north	arm

Write the word under the picture.

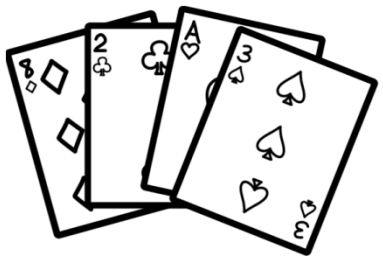	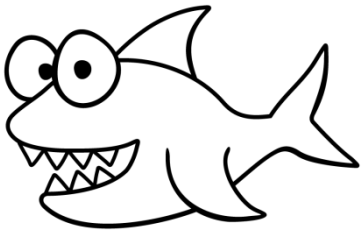	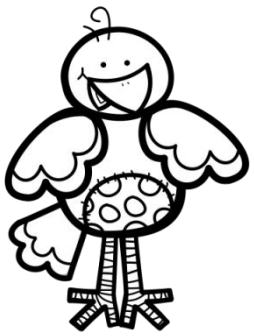

Jessica Travis

MEASUREMENT *Weight*

weight

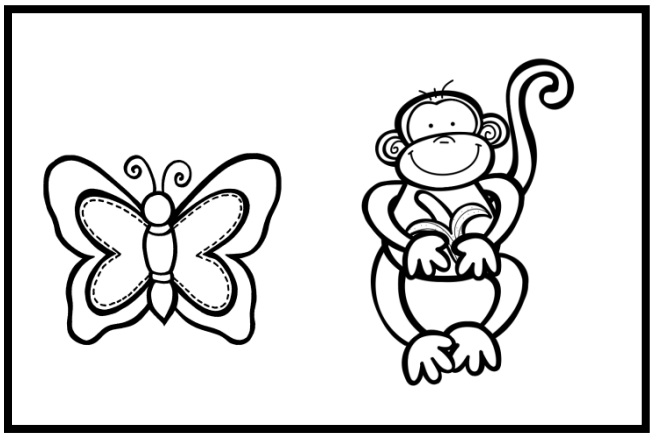

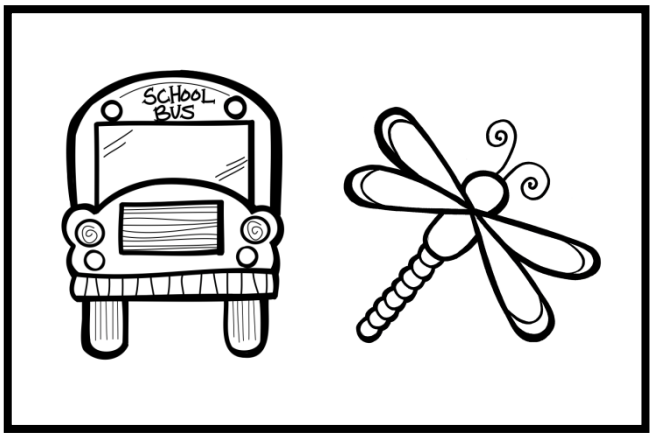

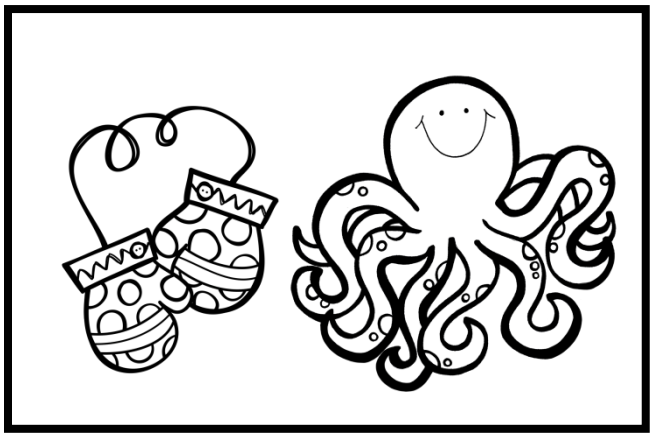

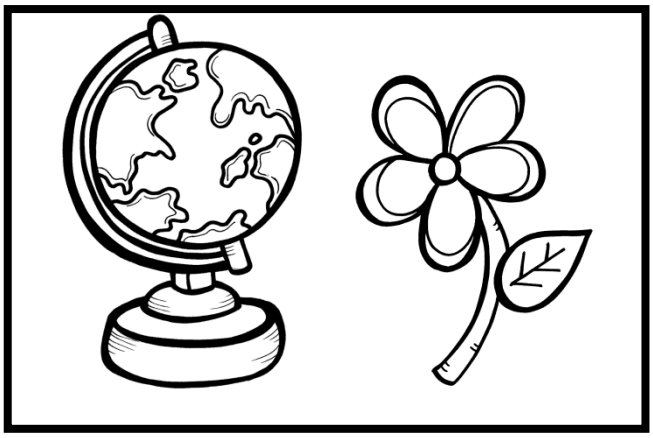

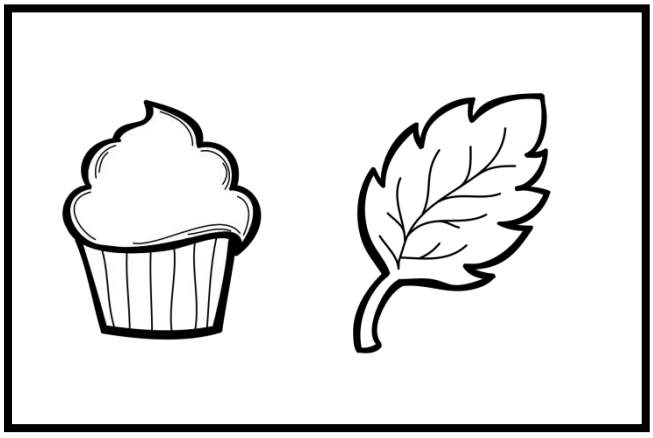

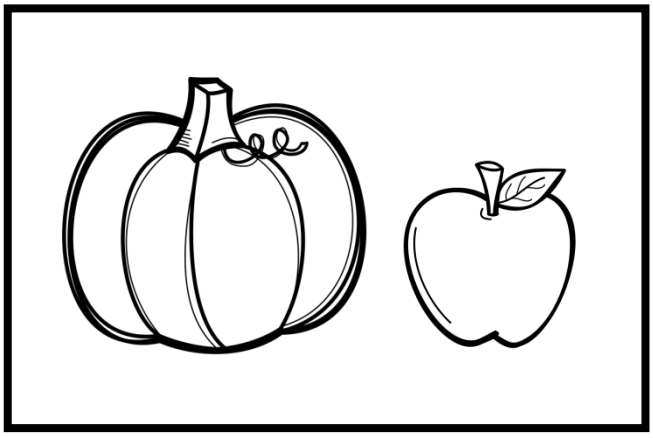

Look at the pictures below.
Color in the picture that weighs MORE - yellow
Color the picture that weighs LESS - green

Jessica Travis

NOUNS & Verbs

review

Read the sentences below.
Circle the nouns in GREEN and the verbs in ORANGE.

The dog runs down the street.

My sister sings at her school.

A bug is crawling on the leaf.

The waves crash onto the beach.

I built a sandcastle.

My mom is baking a cake.

Jessica Travis

PLACE Value

review

Identify the number in each box below.
Draw the tens and ones to match the number.

63

86

41

75

Jessica Travis

DIGRAPHS

review

Identify the words below.
If the word begins with a digraph, color the box YELLOW.
If the word ends with a digraph, color the box GREEN.

chair	path	shine
dish	watch	three
think	shell	ranch

Write the word under the picture.

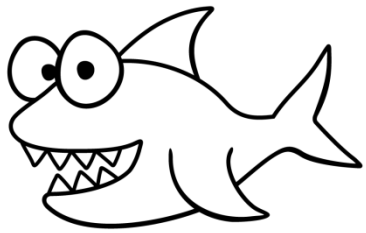	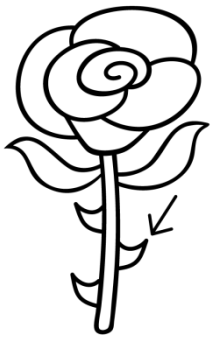	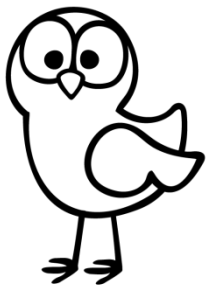

Jessica Travis

FRACTIONS

review

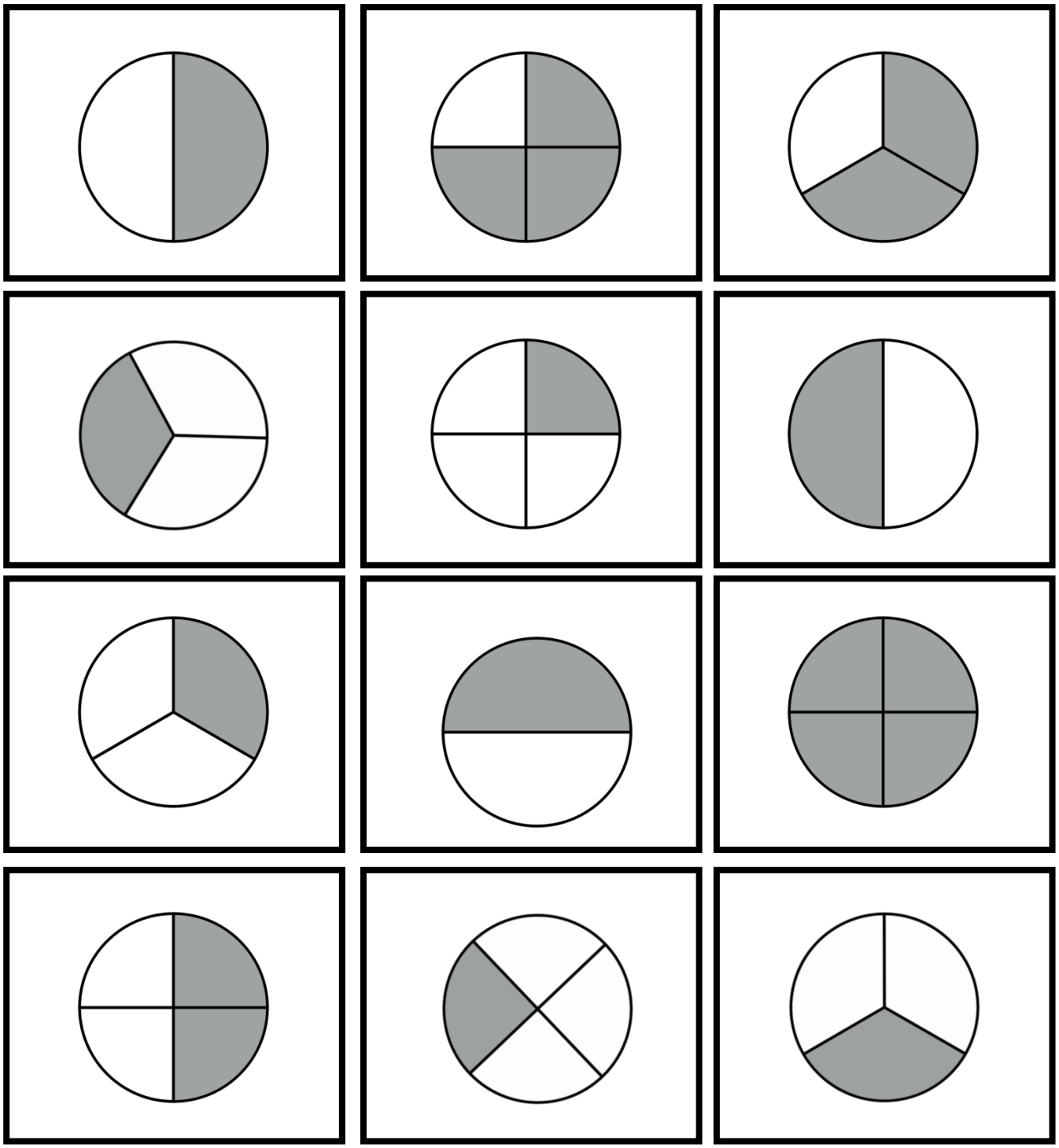

Look at the fractions below. Follow the color code.

halves - green thirds - purple fourths - orange

Jessica Travis

ALPHABETICAL Order

review

Read the words in each box.
Write the words into alphabetical order.

birds beach blanket	
summer sand shells	
food fun friends	

Jessica Travis

ADDITION to twenty

review

Read the addition number problems below.
Follow the color code:
TRUE - orange FALSE - purple.

9 + 6 = 15	7 + 8 = 14	10 + 2 = 12
8 + 8 = 16	12 + 8 = 18	11 + 9 = 20
12 + 7 = 19	14 + 6 = 20	7 + 6 = 10

16 +3 20	14 +2 16	18 + 0 18
15 +4 19	17 +2 15	10 + 7 18

Jessica Travis

COMPARING *Numbers*

review

.Look at the numbers below..
If the number is GREATER than 50 : color ORANGE
If the number is LESS than 50: color GREEN.

16	84	25
92	68	39
57	22	7
60	45	72

Jessica Travis

CONTRACTIONS

review

Read the sentences below.
Identify and circle the contraction in each sentence.

I can't find my shoes.

My mom didn't see the cat.

I'll call you tonight.

I should've called you first.

I've got three cookies.

She won't go in the ocean.

Jessica Travis