SUMMER PACKET

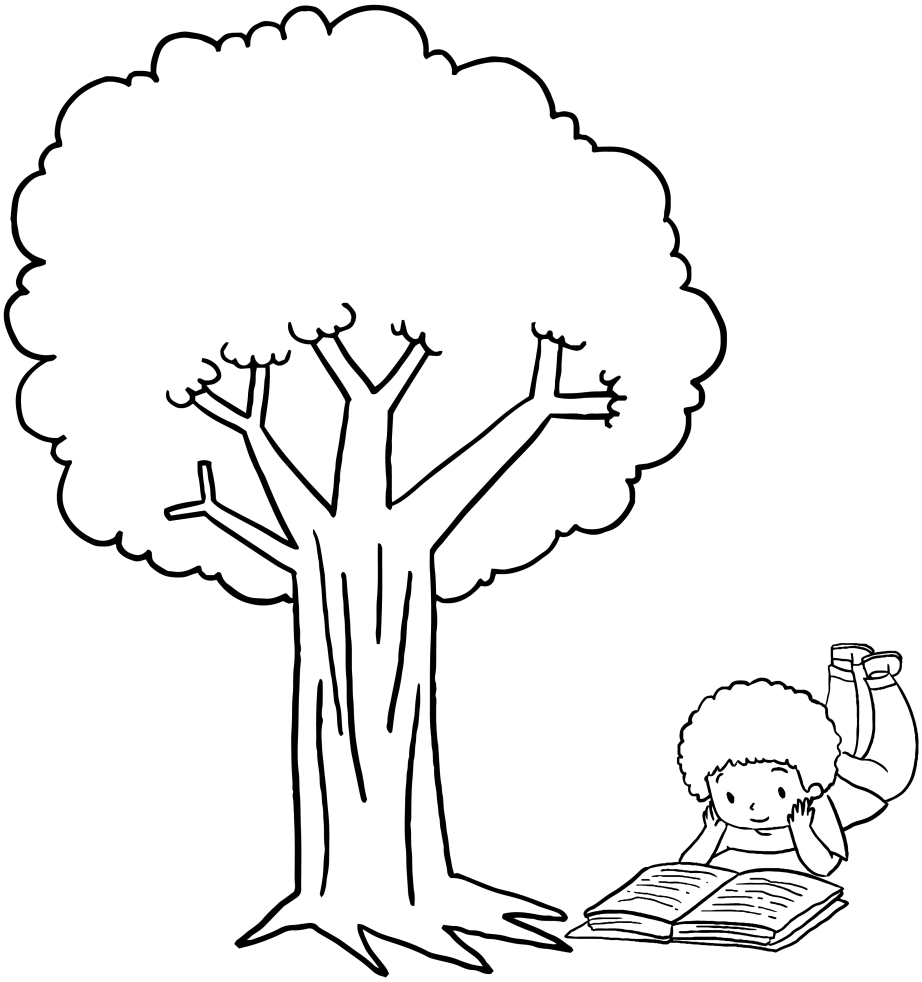

Name: _____

© 2016 Ms. Mai Huynh – www.msmaihuynh.com

Day 1 **Score:** ____/10 = ____% **Name:** _____

1 Identify if the underlined phrase is a cause or an effect.

<u>I rarely flossed my teeth</u> so I got two cavities.

Ⓐ cause Ⓑ effect

2 Write your own cause for the given effect.

Cause: _____

_____

Effect: **The baby started crying.**

4

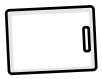

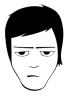

Draw a line to match the word to the correct picture.

bored •

board •

5 Complete the sentence by circling the correct word from the pair of homophones.

Turn on the ____ fan if you get hot.

Ⓐ sealing Ⓑ ceiling

3 Rewrite the sentence on the line with correct capitalization, punctuation, and spelling.

Ms. brown said, Have a great summer!"

_____

6 Write each number in expanded form.

497: _____

2,053: _____

7

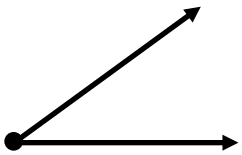

What type of angle is shown?

Ⓐ right angle

Ⓑ obtuse angle

Ⓒ acute angle

8 Write two different multiplication facts for each fact family.

6, 8, 48 _____ × _____ = _____

_____ × _____ = _____

9 Diego has 4 times as many marbles as Claire. If Claire has 6 marbles, how many marbles does Diego have?

Answer: _____

10 Mandy gets 2 times the allowance that Jeff gets. If Mandy gets $ 10 per week, how much money does Jeff get?

Answer: _____

© 2016 Ms. Mai Huynh – www.msmaihuynh.com

Day 2 **Score:** ____/10 =____% **Name:** _____

1 Identify if the underlined phrase is a cause or an effect.

<u>Chris missed one day of summer camp</u> because he was sick.

Ⓐ cause Ⓑ effect

2 Write your own cause for the given effect.

Cause: _____

_____

Effect: **We stayed inside all day.**

4

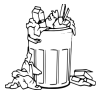

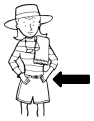

Draw a line to match the word to the correct picture.

waste •

waist •

5 Complete the sentence by circling the correct word from the pair of homophones.

We have to ____ in line for the ride.

Ⓐ wait Ⓑ weight

3 Rewrite the sentence on the line with correct capitalization, punctuation, and spelling.

I bought three book last wednsday.

_____

6 Cross out the factor that does not belong to the number 24.

3 4 6 7 8

7 Write the next three numbers and the rule for each pattern.

71, 66, 61, 56, 51, 46, _____, _____, _____

Rule: _____

8

92	56	43
+ 27	+ 4	− 28
____	____	____

9 Demetri brings $25 to the county fair. He spends $9 on his lunch and $4 on games. Then, his mom gives him $5. How much money does Demetri have now?

Answer: _____

10 Carly has 46 jelly beans. She shares them equally between her 6 friends and then keeps the leftovers for herself. How many jelly beans will Carly get?

Answer: _____

© 2016 Ms. Mai Huynh – www.msmaihuynh.com

Day 3 **Score:** ____/10 =____% **Name:** _____

1 Identify if the underlined phrase is a cause or an effect.

We turned on the air conditioning because <u>it was so hot outside</u>.

Ⓐ cause Ⓑ effect

2 Write your own cause for the given effect.

Cause: **Nando forgot his sunscreen.**

Effect: _____

_____

3 Write the words in order to make a complete sentence.

raven | for | thirsty | desperate | the | water | was

_____

4

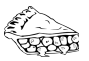

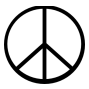

Draw a line to match the word to the correct picture.

piece •

peace •

5 Complete the sentence by circling the correct word from the pair of homophones.

The ____ is the leader of the school.

Ⓐ principle Ⓑ principal

6

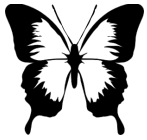

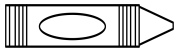

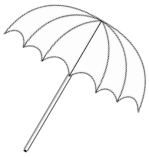

Draw a line of symmetry on each object.

7 Write >, <, or = to compare each pair of numbers.

4,872 ◯ 4,839

26,953 ◯ 27,034

8

8	6	3	7
× 7	× 2	× 3	× 4
____	____	____	____

9 On Monday, 1,796 people visit the mall. On Tuesday, 2,384 people visit the mall. How many people visit the mall in all?

Answer: _____

10 In one day, Keira takes 8,279 steps and Grace takes 6,542 steps. How many more steps does Keira take than Grace?

Answer: _____

© 2016 Ms. Mai Huynh – www.msmaihuynh.com

Day 4 **Score:** ____/10 = ____% **Name:** _____

1 Identify if the underlined phrase is a cause or an effect.

Since <u>the stove is broken</u>, we are going out to eat tonight.

Ⓐ cause Ⓑ effect

2 Write your own cause for the given effect.

Cause: **Regina fell off her bike.**

Effect: _____

_____

3 Write the words in order to make a complete sentence.

newborn | eat | caterpillars | plants | milkweed

_____

4

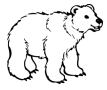

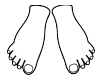

Draw a line to match the word to the correct picture.

bare •

bear •

5 Complete the sentence by circling the correct word from the pair of homophones.

The joke did not make any ____ to me.

Ⓐ sense Ⓑ scents

6 Round to the nearest ten.

53 _____ 99 _____

746 _____ 482 _____

7

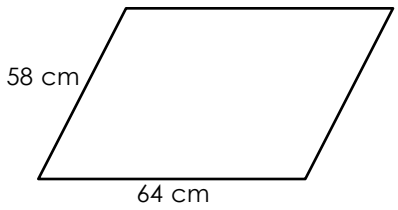

Write the perimeter of the shape.

_____

8

2)24 7)63 9)45 3)21

9 Elton drives 55 miles per hour. How many miles will he drive in 8 hours?

Answer: _____

10 Mina has 462 flowers. If she wants to put 9 flowers in each vase, how many full vases will she have? How many flowers will she have left over?

Full vases: _____ Leftover flowers: _____

© 2016 Ms. Mai Huynh – www.msmaihuynh.com

Hurricanes

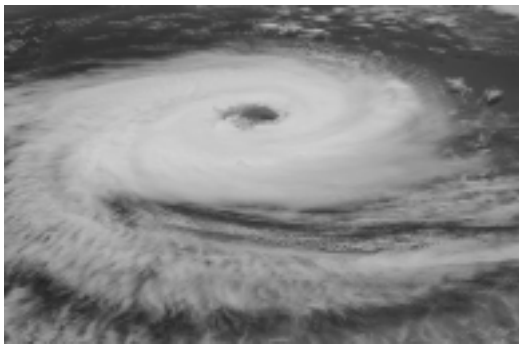

Hurricanes are enormous storms that can be up to 600 miles across. Over the open ocean, a hurricane travels 10-20 miles per hour. Hurricanes rotate around the "eye," which is the center of the storm. The direction of the storms's rotation depends upon the location of the hurricane. Hurricanes in the northern hemisphere (north of the equator) rotate in a counterclockwise direction around the eye. Hurricanes in the southern hemisphere (south of the equator) rotate in a clockwise direction around the eye. While the wind speeds outside the eye of the storm can gust up to 200 miles per hour, the eye remains calm with only light winds.

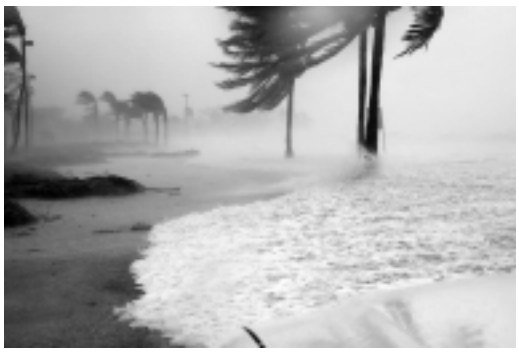

Specific conditions must exist for hurricanes to form. First, the ocean water must be at least 80°F. The warm ocean water causes evaporation making the air moist. The warm, moist air rises, causing air from surrounding areas to be sucked in. This air also becomes warm and moist, and rises too, beginning a continuous cycle that forms clouds. Next, a special force called the "Coriolis Force" causes the whole system of clouds and wind to spin and grow. As the speed increases with the spin of the wind, an eye forms in the center of the storm. Once the wind speeds reach 74 miles per hour, the storm is considered a hurricane.

When hurricanes hit land, they are weakened because they no longer have the warm ocean waters as their source of energy. Even though the hurricanes are weakened upon reaching land, the storms are still strong. Heavy rain, strong winds, and large waves can damage buildings, trees, and cars. Hurricanes often hurt people and animals and sometimes even cause deaths. However, there are many things people can do to stay safe during a hurricane. First, stay away from flood-prone areas, but if you don't live on higher ground, go to a shelter. Next, always stay indoors since there is a lot of flying debris from the strong winds. Also, if an **evacuation** is called, that means it's too dangerous to stay and you should leave the area immediately.

© 2016 Ms. Mai Huynh – www.msmaihuynh.com

Day 5 **Score:** ____/10 = ____% **Name:** _____

Respond to each prompt about the reading passage using a complete sentence.

1 In what type of genre does the passage belong?

_____

_____

2 What is the main idea of the passage?

_____

_____

_____

3 Write two details about the "eye" of a hurricane.

_____

_____

_____

4 In the last sentence of the passage, what does "evacuation" mean?

_____

_____

_____

5 In your own words, explain how hurricanes form.

_____

_____

_____

_____

_____

_____

6

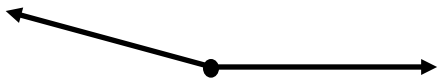

Use a protractor to measure the angle.

_____

7

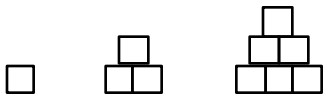

Complete the pattern.

_____

8 Write the missing number in each box.

7 × ☐ = 56 21 = ☐ × 3

9 Jermaine's flight is 180 minutes long. How many hours does he spend flying?

Answer: _____

10 The movie is 2 hours and 15 minutes long. If the movie begins at 5:30 p.m., what time will it be when the movie is over?

Answer: _____

© 2016 Ms. Mai Huynh – www.msmaihuynh.com